SD DAV PUBLIC SCHOOL, JAMTARA

Summer Vacation Assignment (2025-26)

Class: - IV

SUBJECT: ENGLISH

HOLIDAY ASSIGNMENT

SESSION (2025 2026)

CLASS – IV

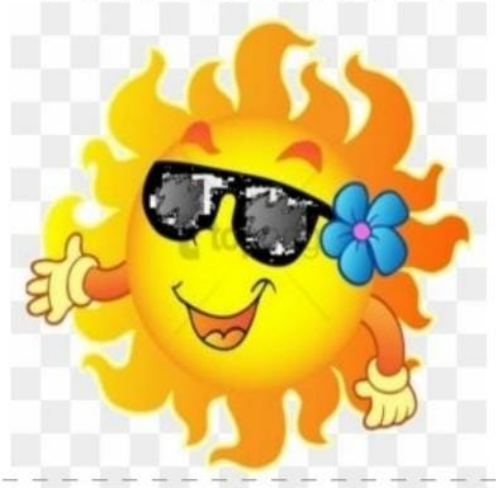

Everything you don't know is something you can learn!

It's not about perfection, it's about effort.

When you bring that effort every single day,

That's when transformation happens.

Excellence is not being the best; it is doing your best.

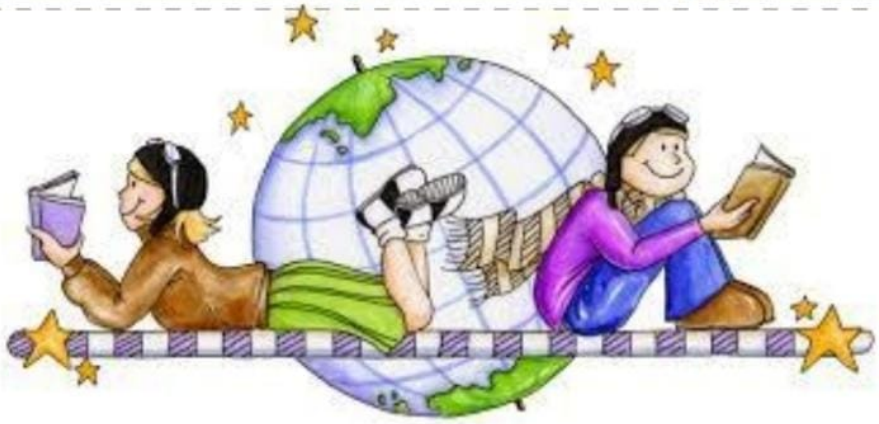

Name:_____Class:_____

PRONOUNS

Examine the pronouns below. Try to remember them.

SUBJECT PRONOUNS	POSSESSIVE ADJECTIVES	POSSESSIVE PRONOUNS
• I	• my	• mine
• She	• her	• hers
• He	• his	• his
• It	• its	-
• You	• your	• yours
• We	• our	• ours
• They	• their	• theirs

Choose and write the correct words.

1. Can I take your ruler? I can't find _____. (I/my/mine)
2. What is the name of _____ cat? (you/your/yours)
3. James is wearing _____ glasses today. (he/his)
4. Sally forgot _____ lunch box on the table. (she/her/hers)
5. Is he a friend of _____ . (you/your/yours)
6. This is Emma. _____ is my best friend. (she/her/hers)
7. Cousins are visiting _____ house tomorrow. (we/our/ours)
8. Henry and Julia changed _____ phones . (they/their/theirs)
9. How can _____ help you? (I/my/mine)
10. My cat likes eating. _____ is fat. (it/its)

© https://brainiacworksheets.com/

Name: ..... Date:.....

Nouns

- **Sort the nouns into the correct boxes below.**

America house class bird running team

love computer Cape Town book singing

peace Monday paper pen family air

swimming crowd Mary flying cup key

commitment phone January group crying chair hate

Proper	Common	Collective
_____	_____	_____
_____	_____	_____
_____	_____	_____
_____	_____	_____
_____	_____	_____

Abstract	Concrete	Gerunds
_____	_____	_____
_____	_____	_____
_____	_____	_____
_____	_____	_____
_____	_____	_____

Name ..... Surname..... No.....

Preposition

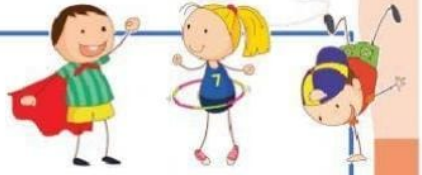

Fill in the blanks with in, on or at.

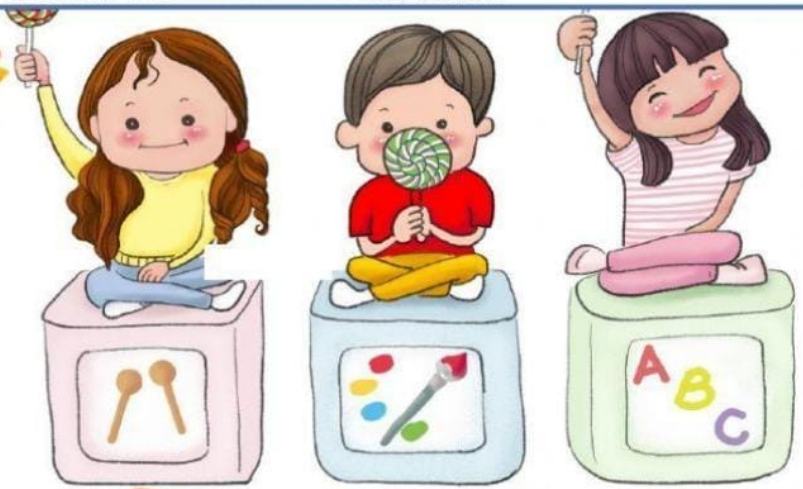

1. The robots are _____ the table.
2. The eggs are _____ the basket.
3. They are _____ school now.
4. Pim lives _____ Sukhumvit Road.
5. Nan lives _____ England.
6. Korn lives _____ 45 New Road.
7. My school finishes _____ five o'clock.
8. We play tennis _____ the evening.
9. _____ Songkran day, we visit our grandparents in Sattahip.
10. She will see you _____ New Year's Day.
11. My father will fly to India _____ Tuesday.
12. He will come back _____ winter.
13. My friends live _____ 115 Sukhumvit Road.
14. Bam will travel to China again _____ December.
15. The birds are _____ the window.
16. My mother is _____ home.
17. My father will go out _____ midday.
18. She will marry _____ May.
19. I get up early _____ the morning.
20. My mother is _____ the room.

LIVEWORKSHEETS

Name: ..... Date:.....

ADJECTIVES

An adjective is a word that describes a person, an animal, a place or a thing.

heavy box

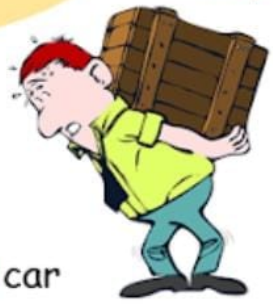

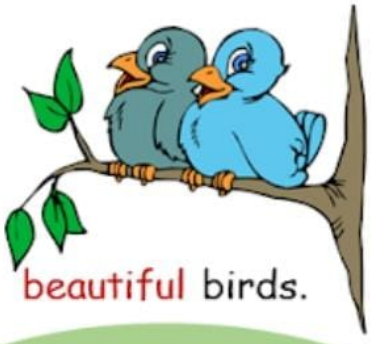

beautiful birds.

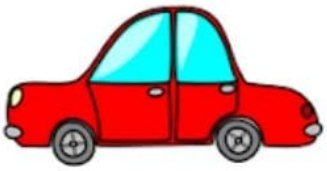

red car

The names of colours, shapes and numbers are adjectives.

Fill in the blanks with suitable adjectives from the options below:

dangerous, three, square, red, difficult, old, four, dirty, blue, long

1. Vinay went for a _____ walk on the beach.
2. The _____ man was sick.
3. The servant cleaned the _____ window.
4. An auto rickshaw has _____ wheels.
5. Have you seen my _____ pencil?
6. The sky is _____.
7. _____ turtles swam in the pond.
8. It was a _____ journey.
9. I tried to finish a _____ puzzle.
10. The magician has a _____ box.

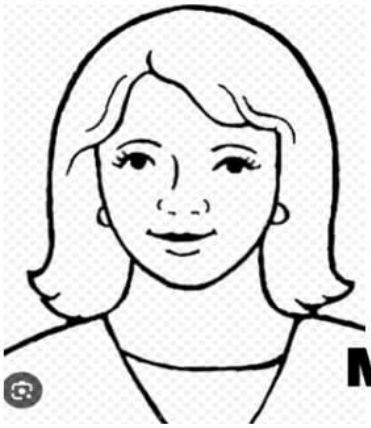

Simile is a comparison of two things using the words 'like' or 'as'. Describe your mother using similes.

For eg.
as beautiful as
a princess.

My Mom is .....

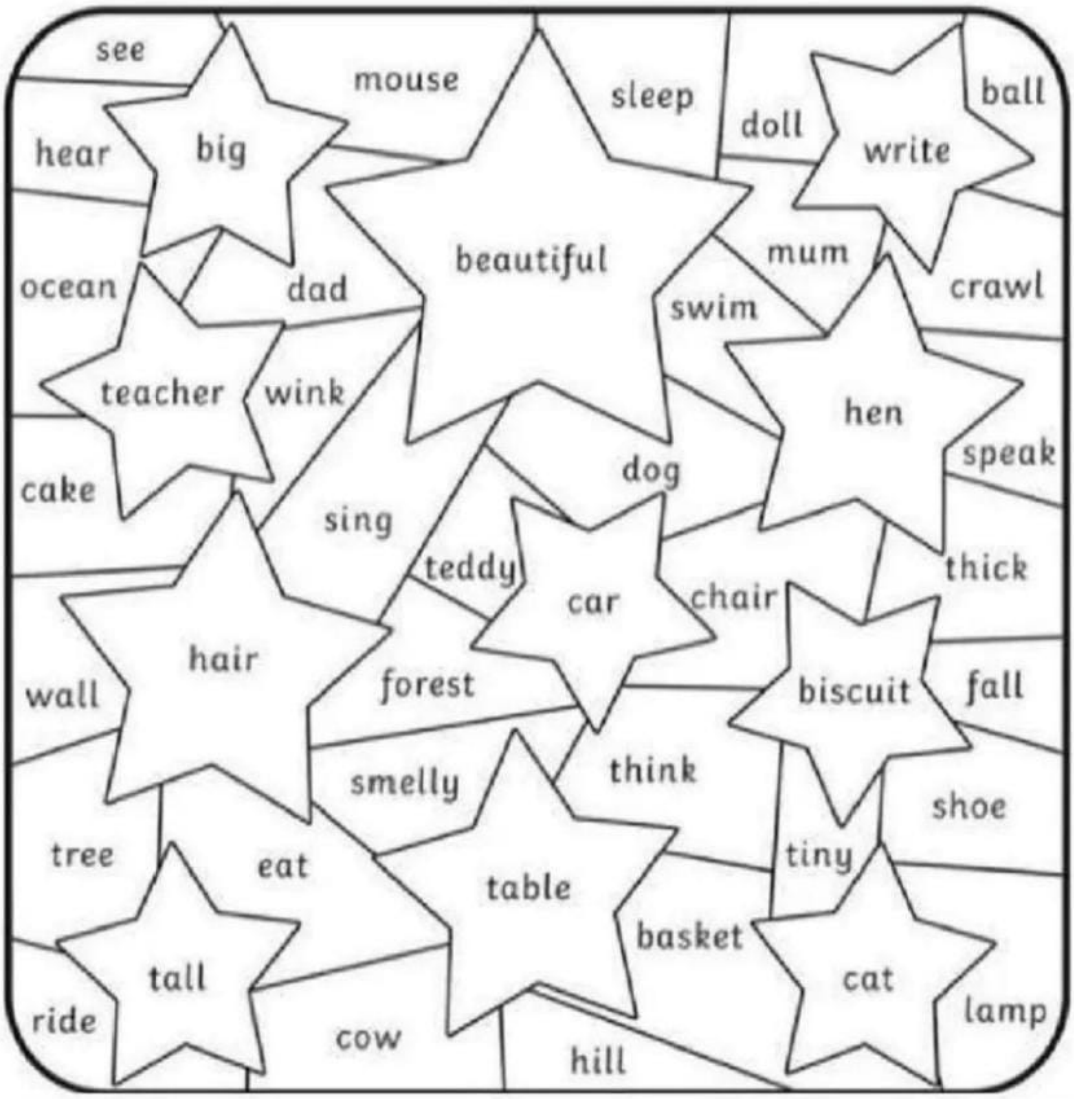

Colour the picture using the key below.

Adjective – Red **Nouns – Yellow** **Verbs – Green**

Do 1page of handwriting in normal font each day

ADD ONS TO MAKE YOUR VACATION MEANINGFUL !!

Childhood is a crucial stage of development. Most of life's important lessons are learnt here! Let us join hands and make sincere efforts to augment and hone the learning process of the child through inculcation of self learning and keen observation. Let us attempt to enable them by allowing them to assume responsibilities of the routine household and shopping chores.(e.g.: laying the table, serving the guests, making their beds, buying groceries from the nearby stores etc.)

Let us make them aware about their social responsibilities which will transform them into a responsible citizen of our society. (e.g.: keeping the surroundings clean, make use of public litter bins, switching off lights / fans / closing the taps properly etc.)They should be taught how to connect with Almighty God through prayers and meditation. (e.g.: daily prayers, thought of the day, meditate to improve the concentration etc.)Socialize and connect with people, neighbours and relatives. (e.g.: meeting & greeting neighbours, helping the elderly around, be friendly to the peers etc.)We wish all the great for your summer holiday time. May all the pleasure in the world embrace you, let your fun endless With friends and family.

SUBJECT: HINDI

सभी प्रश्नों के उत्तर लिखें।
1. दादी माँ ने सुप्पंदी को क्या लाने के लिए कहा**?**
2. दादी माँ ने चप्पलों को बदलवाने के लिए क्यों कहा**?**
3. नीचे दी गई चीजों में से जो चीज गर्म होने पर अपना आकार बदल सकती है उन पर सही का निशान लगाइए -
(क) रेशमी साड़ी
(ख) प्लास्टिक की तार
(ग) मक्खन
(घ) पत्थर
(ड़) आइसक्रीम
(च) लोहे का बक्सा
4. किन्ही दो चीजों के नाम लिखिए जिन्हें हम जोड़ों (दो)में पहनते हैं -
5. नीचे दिए गए संयुक्त व्यंजन वाले शद्वों के समान तीन-तीन शद्व और लिखिए -
(क) क्योंकि -
ख) चप्पल -
(ग) सत्य -
6. शद्वार्थ
क. गायब -
परियोजना कार्य
1. गांधी जी से जुड़ी कोई तीन चीजों के चित्र बनाकर उनके नाम लिखें**?**
2. चंद्रबिंदु और बिंदु वाले **20-20** शद्व लिखें**?**
3. 10 संज्ञा शद्व से वाक्य बनाएं**?**
4. 10 सर्वनाम शद्व से वाक्य बनाएं**?**
5. अवकाश के लिए पत्र लिखें और याद करें**?**
6. जीवन में अनुशासन मेरा विद्यालय पर अनुच्छेद लिखें**?**
7. 50 विलोम शद्व लिखें**?**

SUBJECT: MATHEMATICS

OBJECTIVE TYPE

A. Choose the correct answer-

1) The largest 6-digit number is
   a) 1,00,000 b) 9,99,998 c) 9,99,999 d) 1,00,001
2) The place value of 8 in 8,43,969_
   a) 80 thousand b) 8 lakh c) 80 lakh d) 8 thousand
3) What number does 5 ten thousand +7 hundreds +3 tens + 6 ones make?
   a) 5,736 b) 5,00,736 c) 50,763 d) 50,736
4) 35 tens +.....= 351
   a) 10 b) 1 c) 0 d) 11

B. Fill in the blanks

5) The numeral for one lakh thirty-eight thousand seventy is.....
6) 10,000 less than 1, 11,111 is,..... .
7) 45,000 is one more than..... .
8) The digit 6 in 16,421 belongs to the.....period.
9) 90+.....+ 899 = 99+.....+90

C. Answer the following

SUBJECTIVE TYPE

10) Arrange the numbers in ascending order

    54,999; 99,545; 95,449; 54,990

11) What is 77,655 more than 99,999?
12) Build the greatest and smallest 5-digit number using the digits 6,0,2,4,1 withoutrepeating the digits.
13) Compare using the symbol (<, > or =)

a) 93,339 ☐ 9,93,339

b) 3,00,000 ☐ 300 thousand

D. Answer the following

14) Draw the place value chart for 3,10,579
15) Subtract 67,429 from 9, 01,000 and check the answer.
16) Akash spent money buying the following items in a star supermarket.

    10 kg of wheat for 660 and 1 kg of sugar for 45.50

    Prepare a bill and find the total amount to be paid.

17) Solve 45,090 - 9124 + 13,122

E. Answer the following

18) The female population of the state of Goa is 7, 93,810. Write the following for the given numeral.
    a) Write the number name

b) Write the expanded form
c) Find the predecessor
d) Write the face value of 7 in 7,93,810.

19) A cycle factory produced 19,050 bicycles in the year 2010. In the year 2020, it produced 25,780 bicycles. How many more bicycles were produced in 2020?

Project work on chart paper

Draw the following:-

PLACE VALUE CHART

PERIOD →	LAKHS	THOUSANDS		ONES		
PLACE →	Lakhs (100000)	Ten Thousands (10000)	Thousands (1000)	Hundreds (100)	Tens (10)	Ones (1)

SUBJECT: SCIENCE

1)The body organs that cannot be seen from outside are called _____ organs.

2. Flat teeth are in the _____ of the mouth.

3. Tongue is used for _____ and _____.

4. Saliva is secreted by _____

5. Flies can transfer _____ to uncovered food.

6._____ is the underground part of a plant.

7. Roots absorb _____ and _____ for the plant.

8 Neem and peepal have _____ roots.

9. _____ and _____ are edible roots.

10) Mangrove plants have _____ roots.

Answer the following Questions

.1) List five good habits that should be taken care of at the time of eating food.

2) Why is washing of fruits and vegetables important for us?

3) In what way are the roots of banyan tree and maize 'special

4)'?Why do aerial roots need to come out of the soil?

5)In what way(s) is the tap root different from the fibrous root?

6) Write keywords of ch- 1,2

7)Draw and label Human digestive system

8) Draw breathing root, supporting root, edible roots

9)paste one tap root and one fibrous root on a 4 size chart paper and paste the paper in your copy.

Project work

**********"

Take some playing dough (clay) and a few peeled peanuts.Role the clay into the shape of jaw and place the peanuts the way your teeth are arranged also name the teeth.

SUBJECT: SST

1. Write all difficult words and their meaning in English and Hindi both (chapter 01,02,03) and learn.
2. Write all do you know and learn chapter 01,02 and 03.
3.Write all questions and answer of chapter 01 and 02.
4. Project work
On the chartpaper or thermocol sheet draw a map of India and show all states of India.
5. Where do you want to visit in summer vacation and why ? Write in 10 sentences.

DRAWING

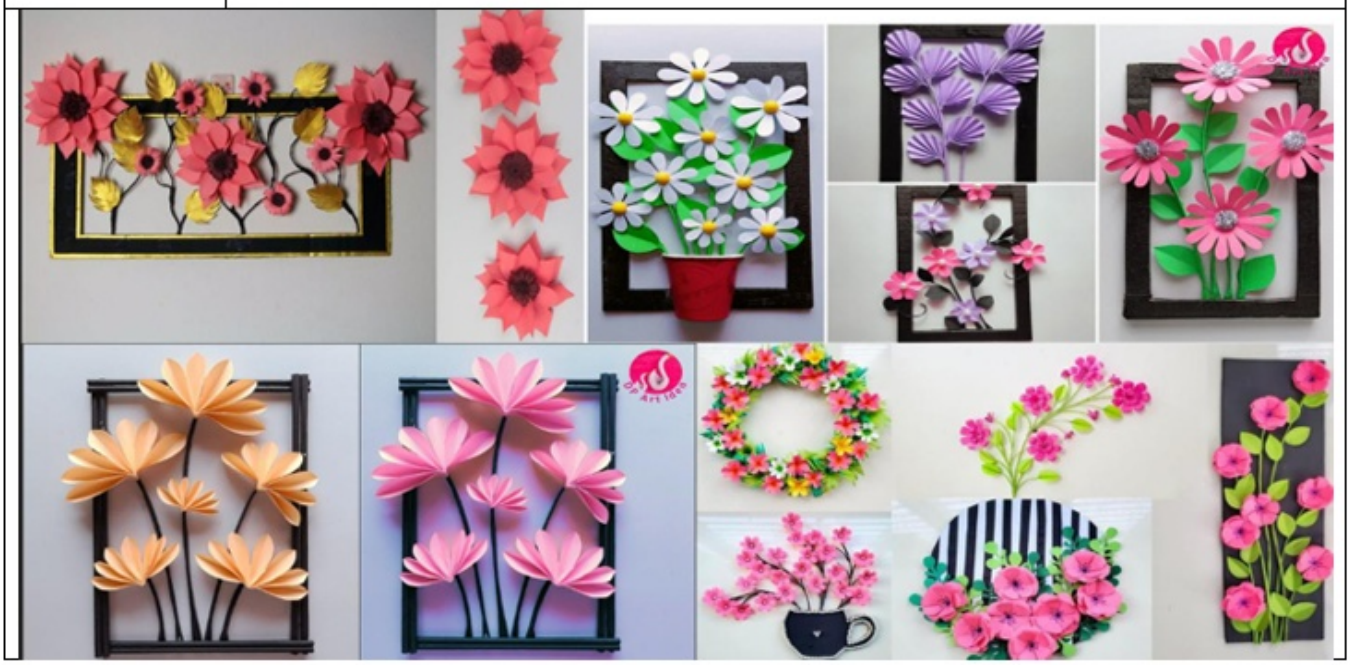

SL.NO.	CLASS	ASSIGNMENT PG. NO. (FROM BOOK)
1.	Class - 4	UP TO COMPLETE PG. NO.- 12
2.	PAPER CRAFT	